Pondok Ibu
Pusat Informasi dan Inspirasi Keluarga Sehat dan Bahagia

PENJUMLAHAN SEDERHANA DENGAN ALAT TRANSPORTASI

Petunjuk: Ada berapakah alat transportasi di setiap kotak di bawah ini?

CONTOH

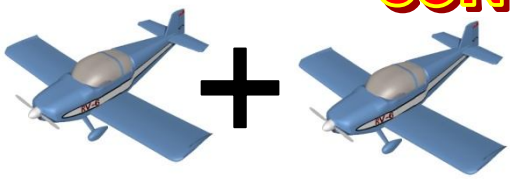

+ = 2

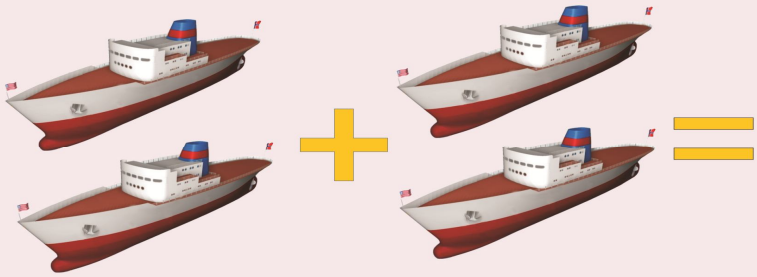

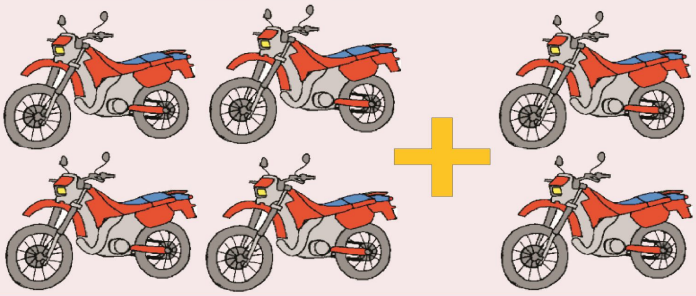

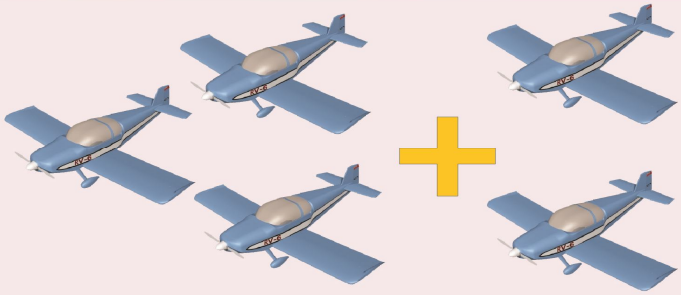

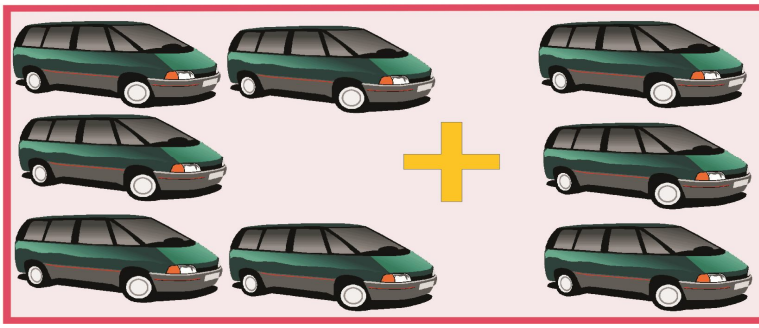

Copyright©2014
www.PondokIbu.com